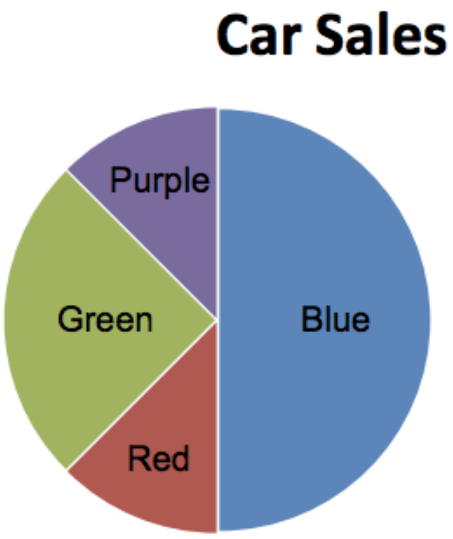

1 A car salesman sold 40 cars last month. The circle graph shows the results of his sales by color.

Identify the car color that most likely represents exactly 10 cars.

A) Blue

B) Red

C) Green

D) Purple

watson

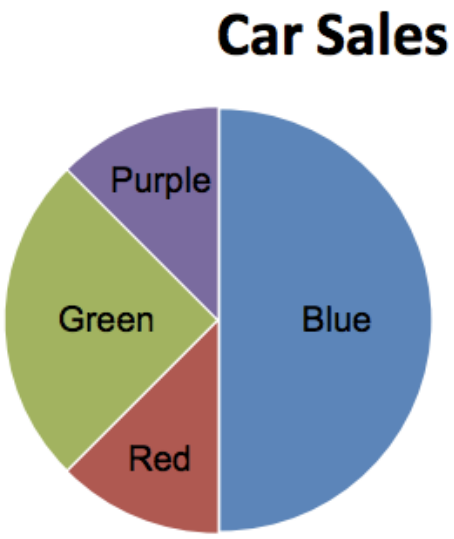

2 A car salesman sold 40 cars last month. The circle graph shows the results of his sales by color.

Identify the car colors that could represent a combined total of 25 cars

A) Blue & Red

B) Red & Green

C) Green & Blue

D) Purple & Red

watson

3 Which bar graph matches the circle graph?

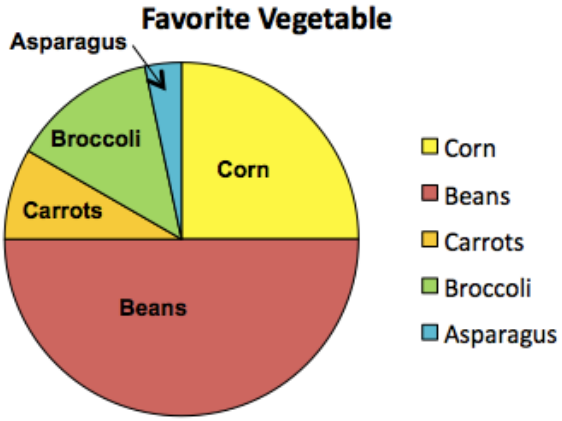

A

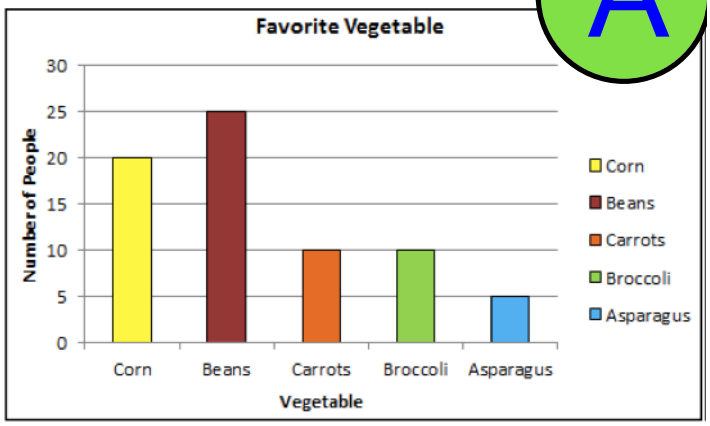

B

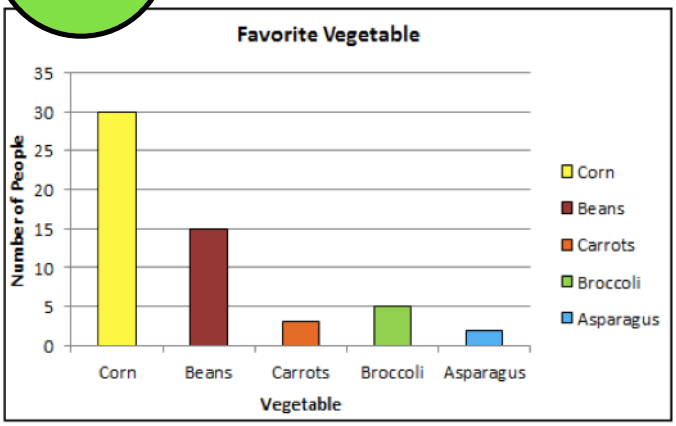

C

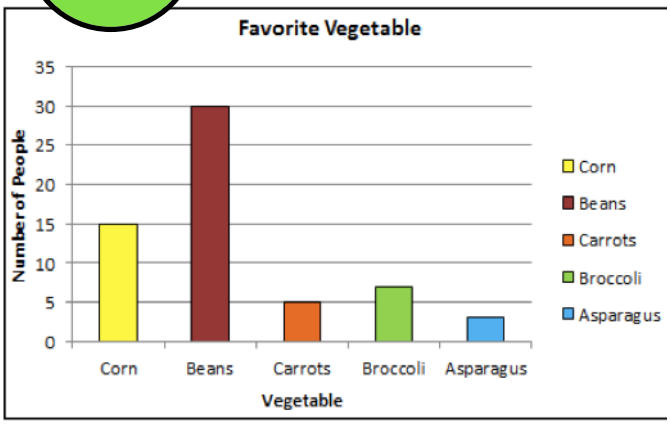

some of
my own

watson

4

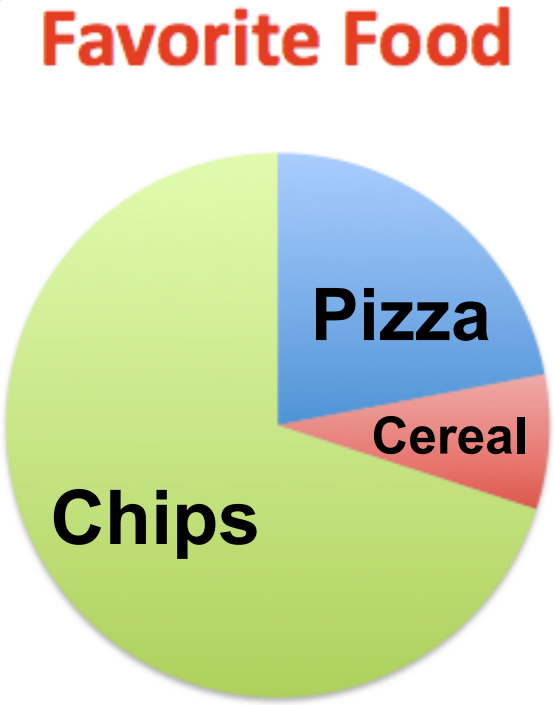

The percentage of students who choose chips as their favorite food was:

A 49%

B 59%

C 73%

D 80%

watson

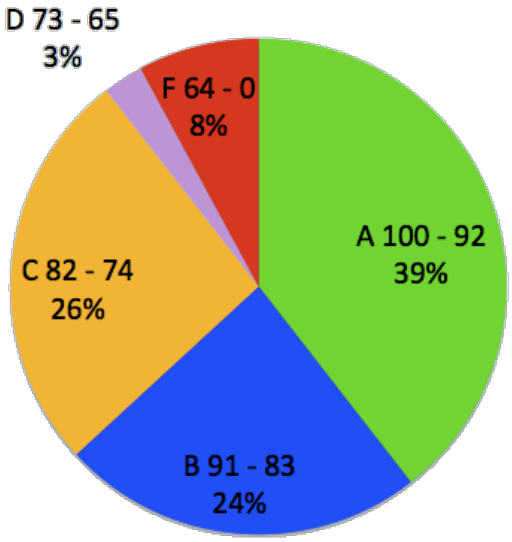

5

6th Grade Circle Graph Quiz
(38 Students in Pd 1, 3, 5)

What fraction of students scored between 91 - 83?

A) $\frac{6}{25}$

B) $\frac{24}{50}$

C) $\frac{12}{40}$

D) $\frac{1}{4}$

watson

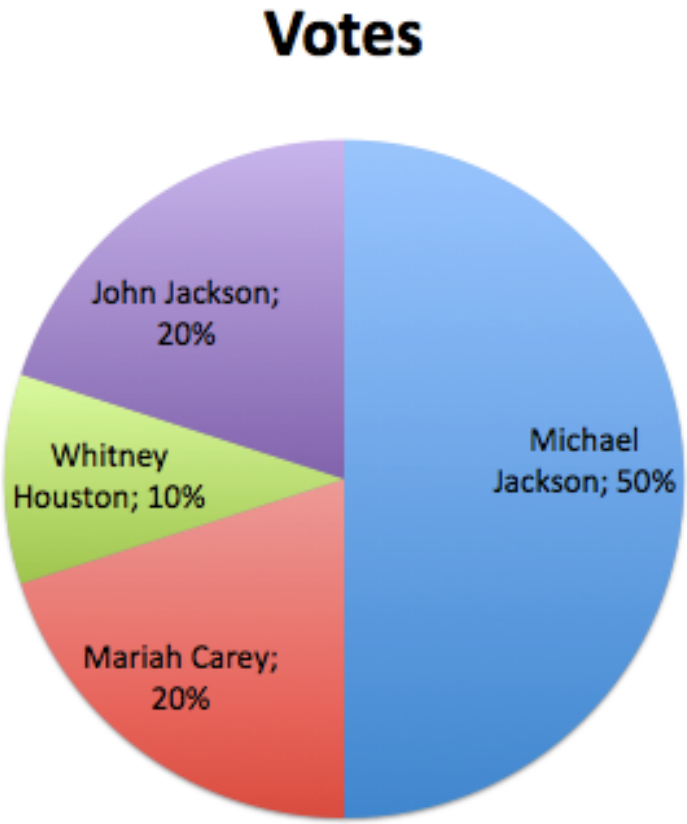

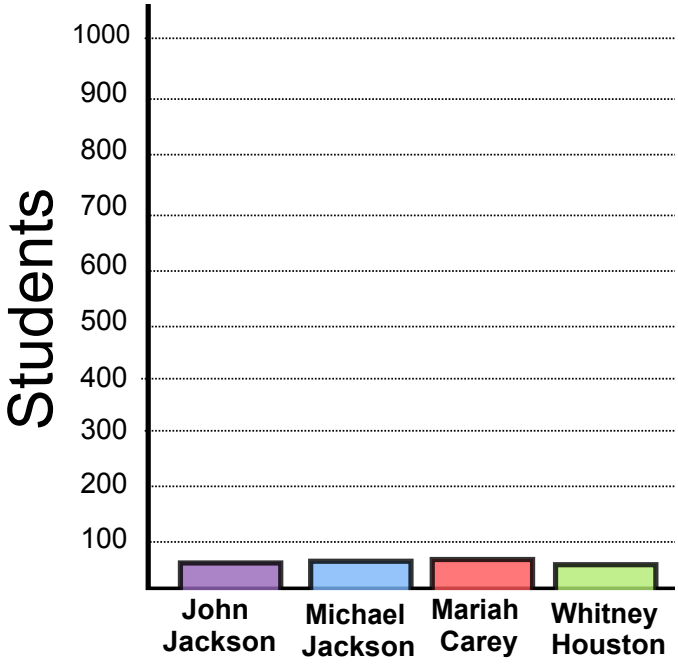

If 1000 students were surveyed, graph the number of votes for each singer using the bar graph.

6 **Students were asked about their favorite singers**

Favorite Singer	Votes
Michael Jackson	136
Mariah Carey	68
Whitney Houston	34
John Jackson	34

Which pie graph represents the data correctly?

A

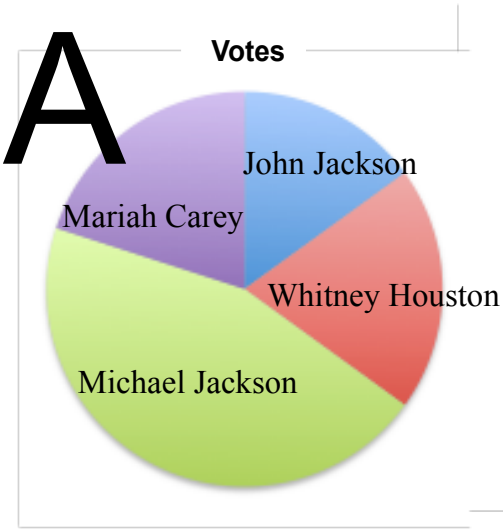

B

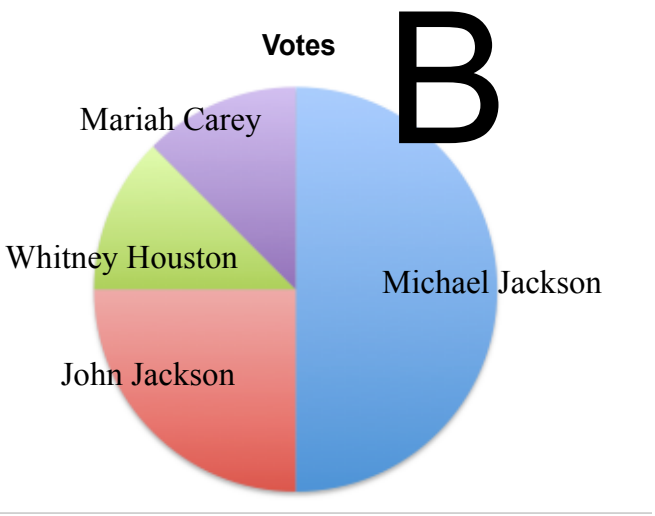

C

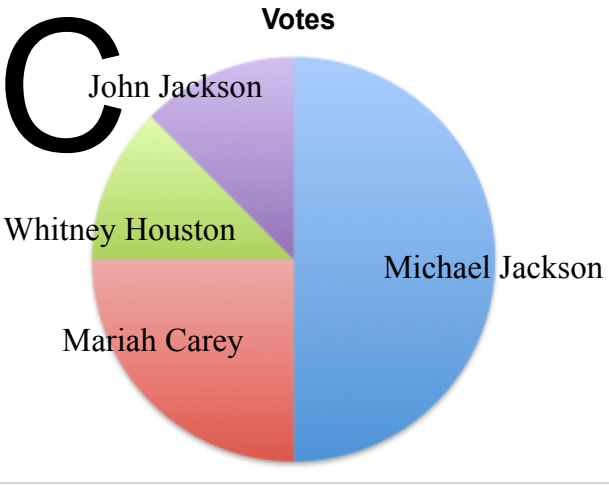

D

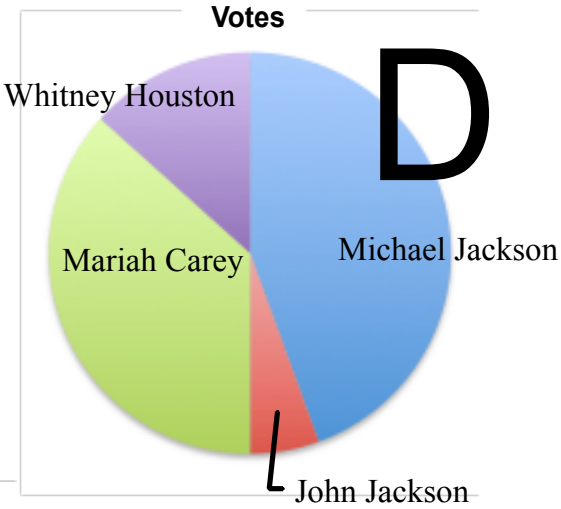

7 48 kids were asked what pizza they wanted at a end-of-year party: pepperoni, cheese, or bacon. The results are recorded in the table below:

Pizza Type	Number of Votes	Percent
Pepperoni	16	33%
bacon	12	25%
Cheese	20	42%

A) 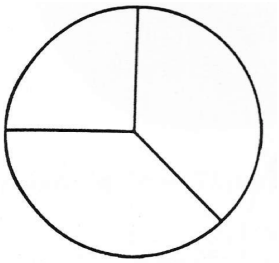

B) 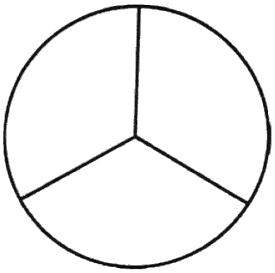

C) 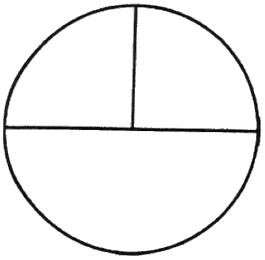

D) 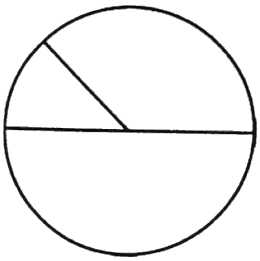

watson

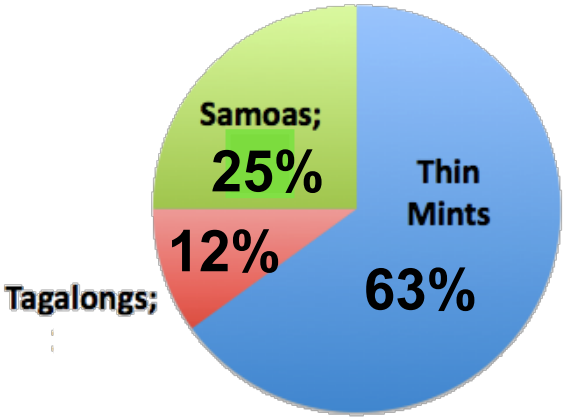

8 **Boxes Of Cookies Sold**

If 300 boxes were sold, how many samoas were sold?

A 25

B 250

C 225

D 75

watson

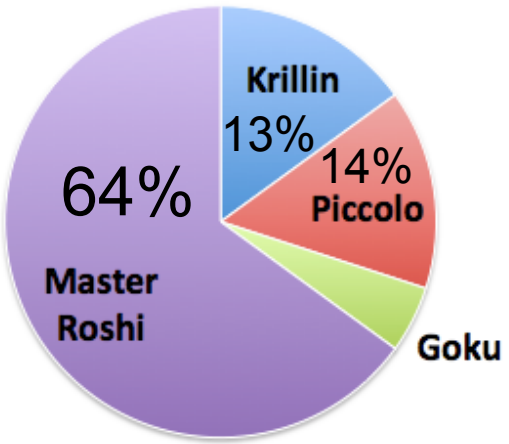

9 **Students' Favorite Dragon Ball Characters**

(200 Students Surveyed)

What percent of students voted for Goku?

A 27%

B 9%

C 91%

D 10%

watson

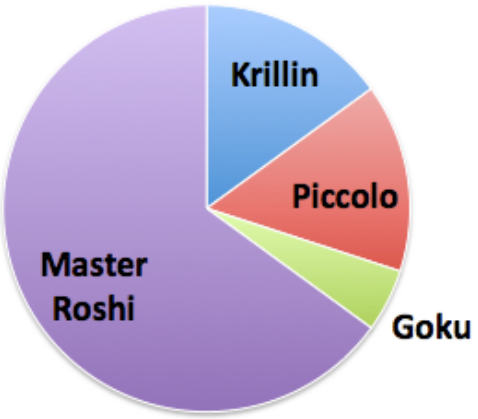

10 **Students' Favorite Dragon Ball Characters**
(200 Students Surveyed)

What percent is closest to representing Master Roshi ?

A 65%

B 50%

C 35%

D 75%

watson

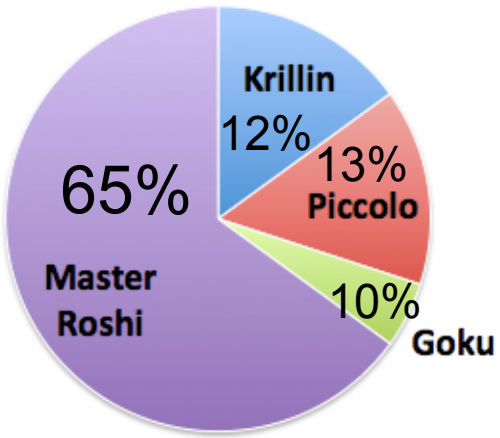

11 **Students' Favorite Dragon Ball Characters**

(200 Students Surveyed)

How many students voted for Piccolo?

A 26

B 24

C 13

D 130

watson

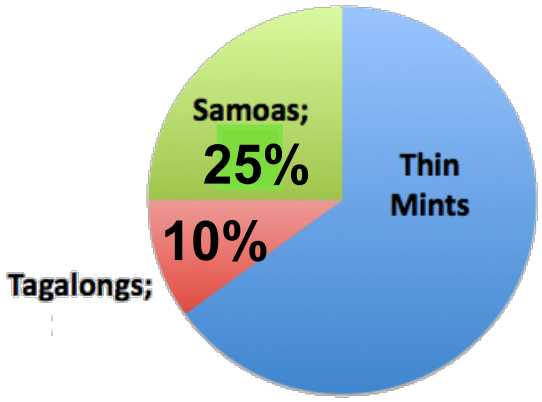

12 **Boxes Of Cookies Sold**

What percent of *thin mints* were sold?

A 35%

B 15%

C 75%

D 65%

watson

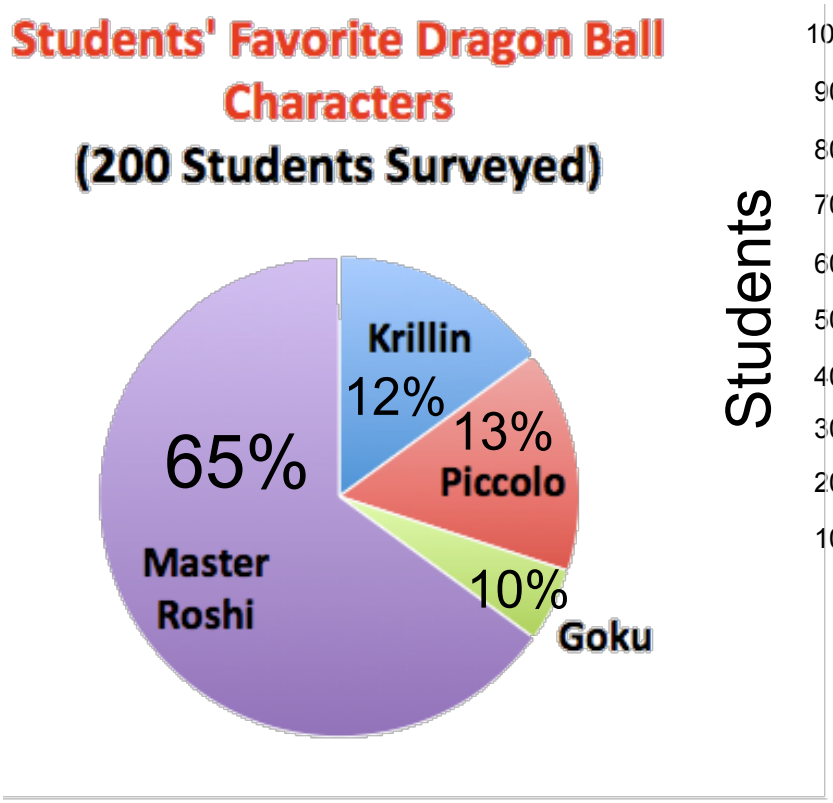
Students' Favorite Dragon Ball Characters
(200 Students Surveyed)
Krillin
12%
13%
Piccolo
10%
Goku
65%
Master Roshi

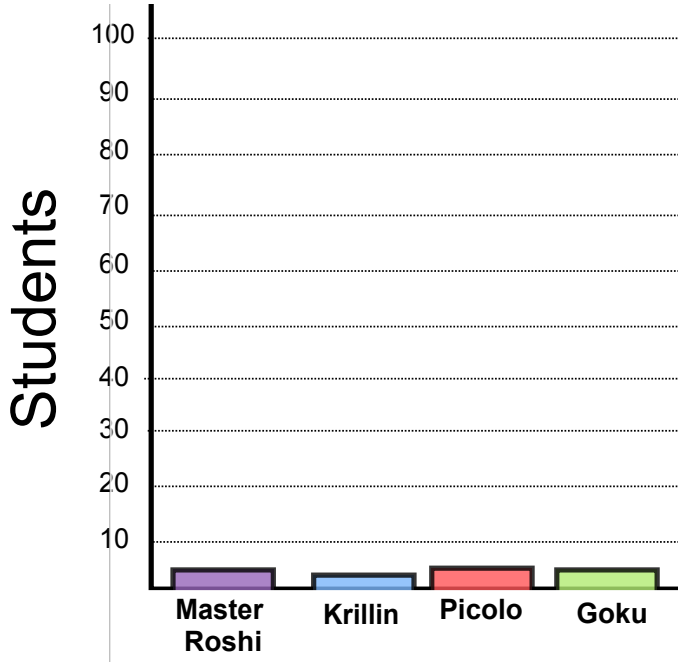
Students
100
90
80
70
60
50
40
30
20
10
Master Roshi
Krillin
Picolo
Goku

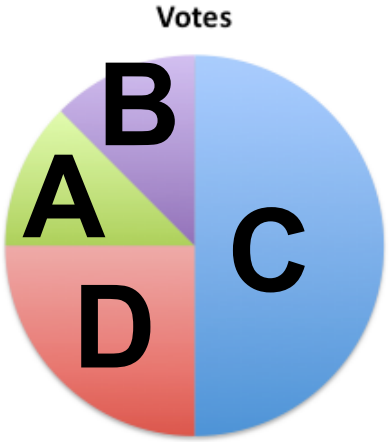

13 **Franklin Military Academy surveyed the students, asking them to vote on which of the following phones they liked best:**

Favorite Smart Phone	Votes
Galaxy S3	156
iPhone 5	78
Samsung Razor	37
Blackberry 9	41

Which section represents the iPhone?

watson